FUN SHEET

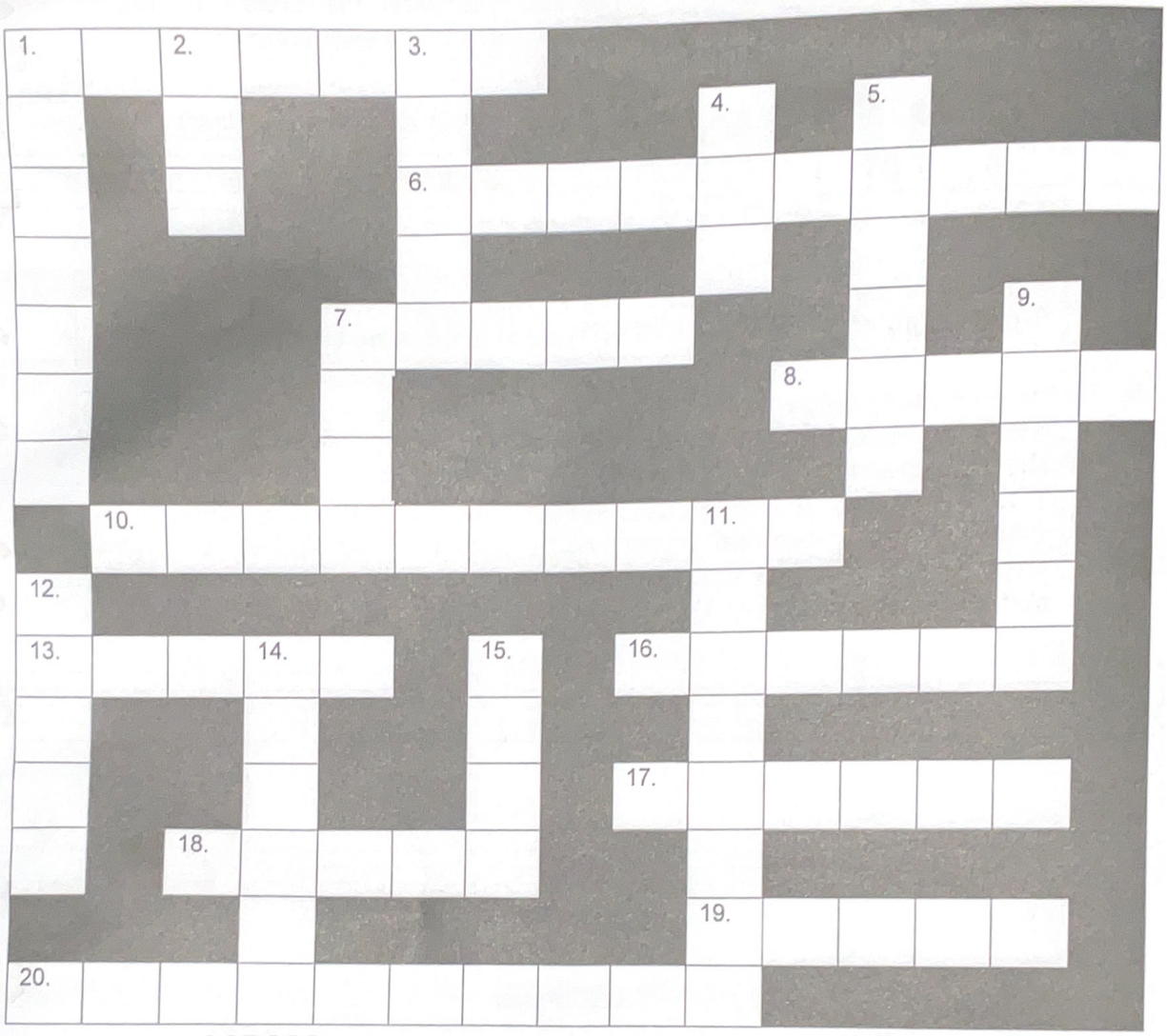

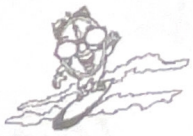

ACROSS

1. A walking *tempo*
6. Italian words for "moderately soft" (mp)
7. Scale degree one
8. Don't give up so you can always say, "I _____."
10. Italian word for "very soft" *(pp)*
13. Three or more tones sounding together
16. A slow *tempo* *(see p. 50)*
17. A word that means "high" *(see p. 1)*
18. When should you end your musical studies?
19. A three-note chord *(see p. 52)*
20. Italian word for "very loud" *(ff)*

DOWN

1. A fast *tempo*
2. Abbreviation for *diminuendo*
3. The speed of a piece
4. Bass means ___. *(see p. 1)*
5. Gradually slow down
7. A small city
9. Smoothly connected *(see p. 51)*
11. Moderate rate of speed
12. Another name for the treble clef
14. Play or sing it again
15. A curved line written over or under notes in a phrase

WORD BANK: *Adagio, Allegro, Andante, Chord, Dim., Fortissimo, G Clef, Legato, Low, Mezzo Piano, Moderato, Never, Pianissimo, Repeat, Ritard, Slur, Tempo, Tonic, Town, Treble, Triad, Tried*

Ledger Lines

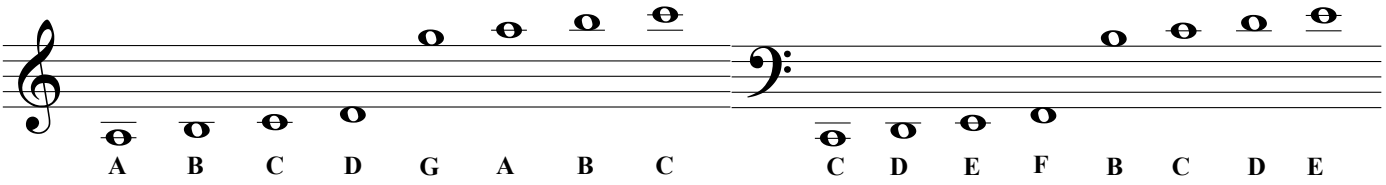

Ledger lines extend the staff upward and downward, to allow notes to be written beyond the five lines of the staff. The following shows examples of notes that can be written above and below the staff using ledger lines.

1.

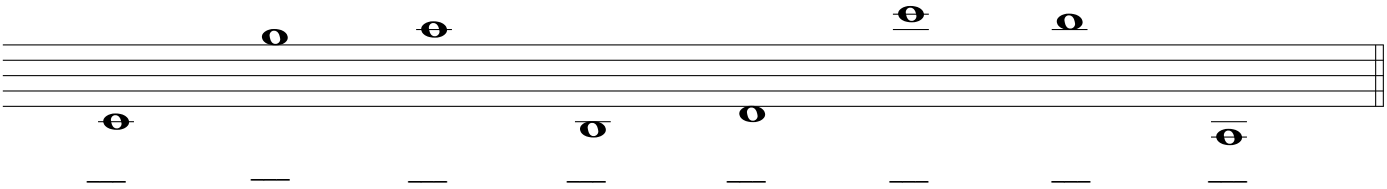

Draw a treble clef at the beginning of the staff and write the letter name of each note.

2.

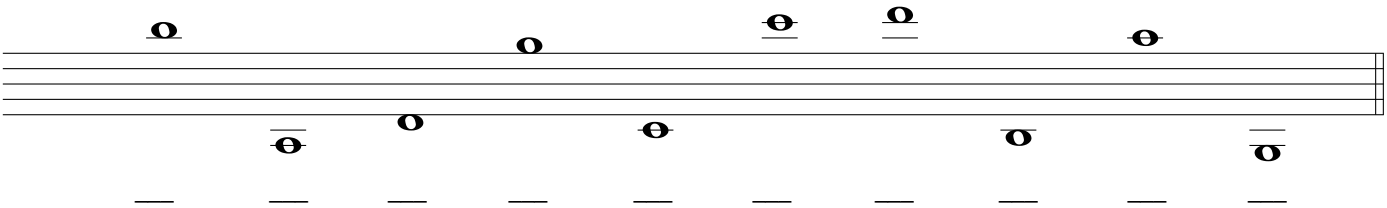

Draw a bass clef at the beginning of the staff and write the letter name of each note.

3. Draw the indicated notes. Use ledger lines to draw the specified number of pitches without duplication.

Example

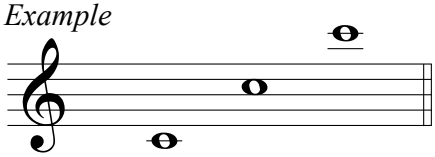

3 Cs

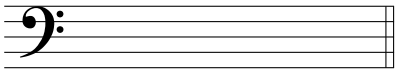

3 Ds

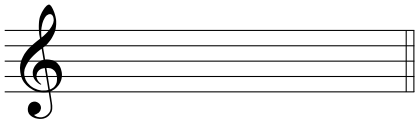

3 As

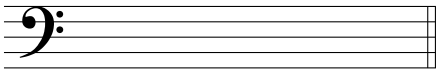

3 Es

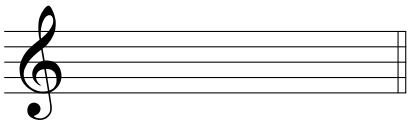

2 Fs

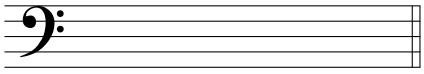

3 Bs

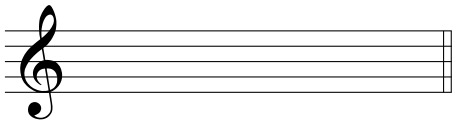

2 Gs

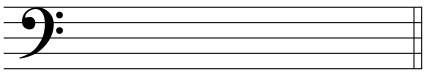

3 Cs

Week 7 Theory Academy Homework

NAME_____

Name the notes on the different staves. Be sure to look at the clef you are in!

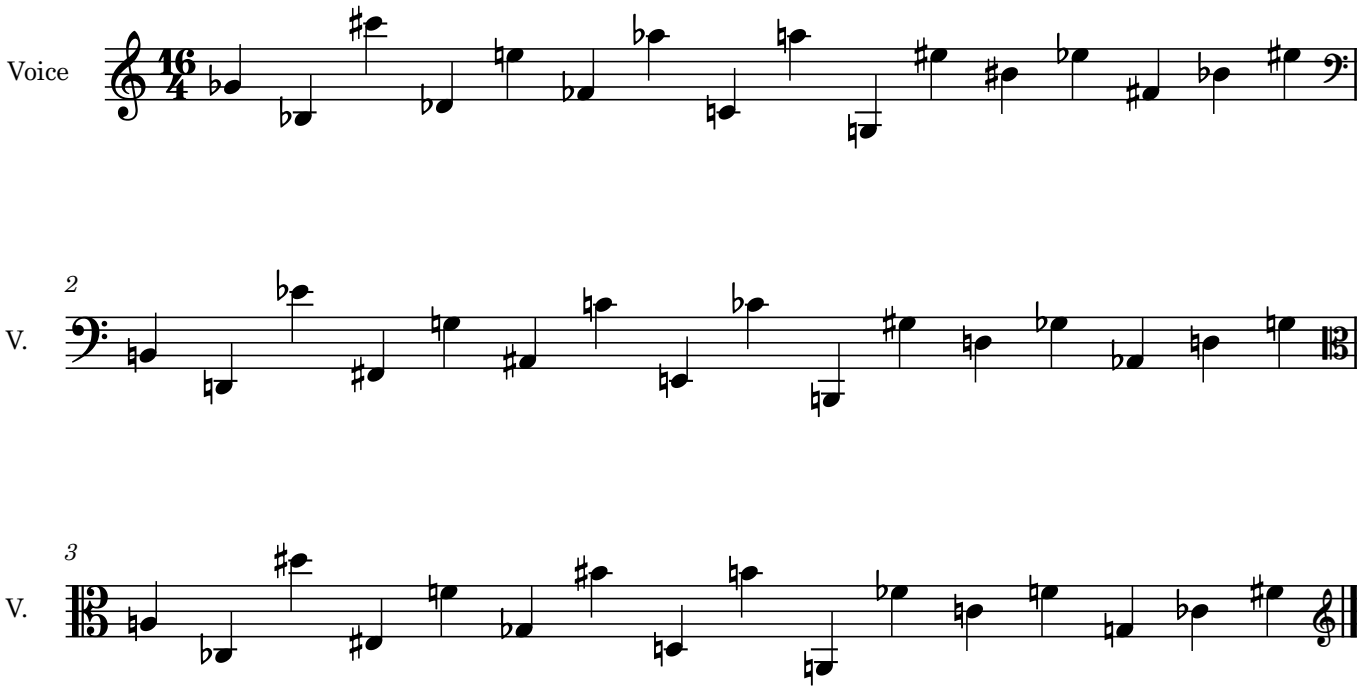

On the staff below, practice drawing several Treble Clefs, Bass Clefs, and Alto Clefs.

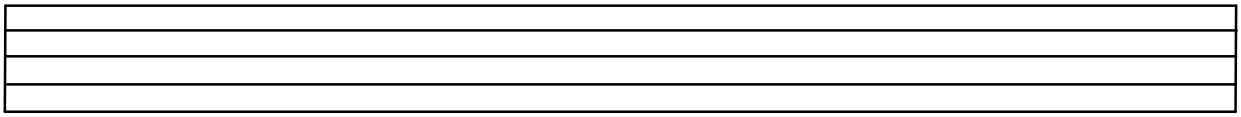

For the rest of the page, come up with a countable rhythm similar to the ones we have done in class! Take a look at your notes if you get stumped.

Scale Degree Names Practice

Key:	C	G	F	D	A
Tonic					
Supertonic					
Mediant					
Subdominant					
Dominant					
Submediant					
Leading-Tone					

NAME _____

Using the WWHWWWH pattern, write the specified major scales without using key signatures.

E major scale

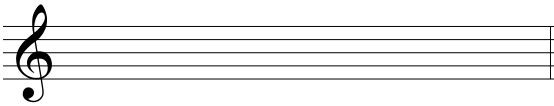

B♭ major scale

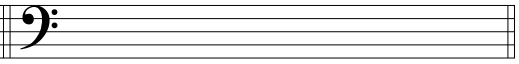

C♯ major scale

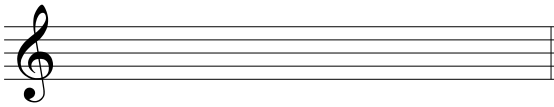

A♭ major scale

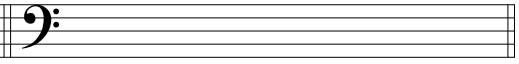

Specify the major key given the key signature.

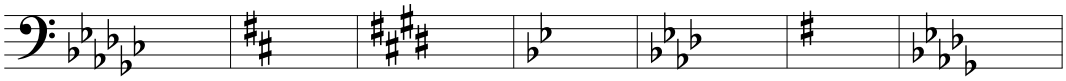

1 2 3 4 5 6 7

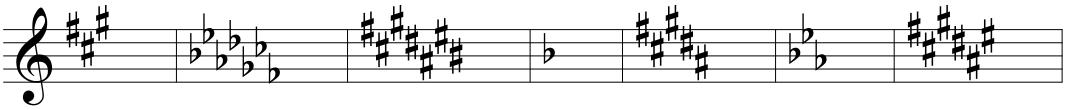

8 9 10 11 12 13 14

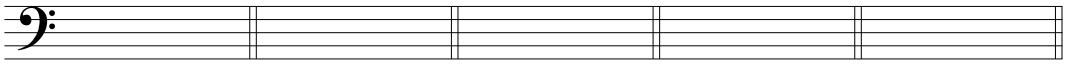

Write the major key signature for each key given. Be sure to use the correct order for sharps and flats.

1.

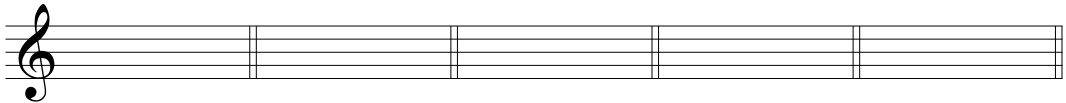

E♭ major 2. C♯ major 3. G♭ major 4. D major 5. F major

6.

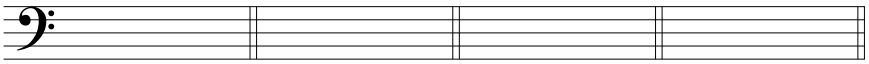

B major 7. D♭ major 8. F♯ major 9. A♭ major 10. G major

11. C♭ major 12. A major 13. B♭ major 14. E major

The Grand Staff

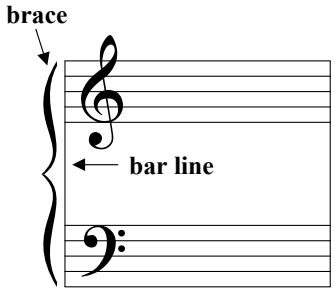

The **grand staff** represents the treble staff and bass staff joined together.

The brace is a curved line and bar line that combines the treble and bass staff.

A ledger line is a small line added to the note when it is either above or below the staff.

The Middle C note is on the ledger line that is between the treble and bass staff.

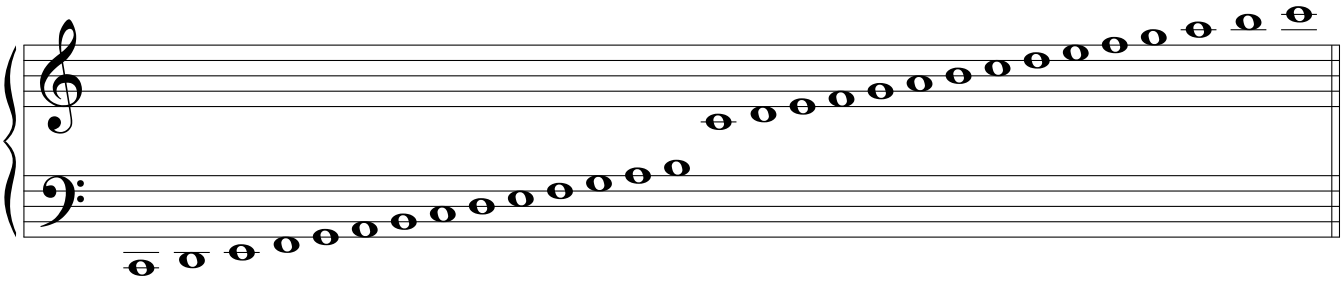

C D E F G A B C D E F G A B C D E F G A B C D E F G A B C

1.

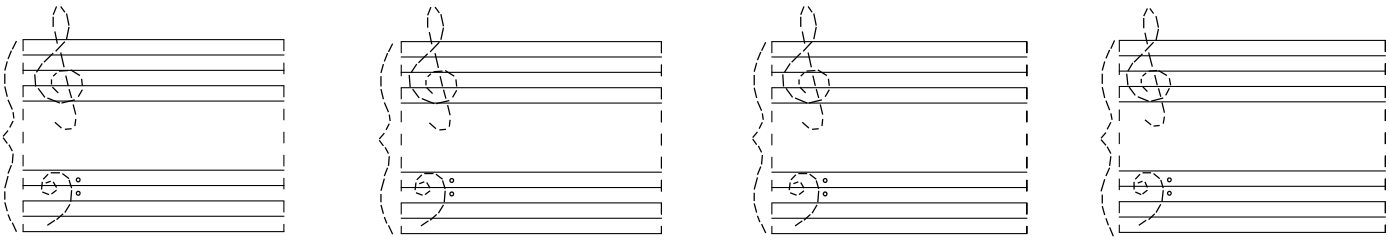

Draw the grand staff by tracing the braces, bar lines, and clefs.

2.

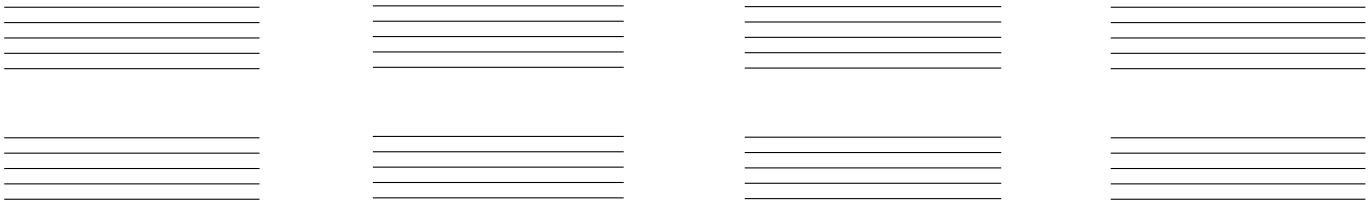

Turn the following staff into grand staff by adding braces, bar lines, and clefs.

3.

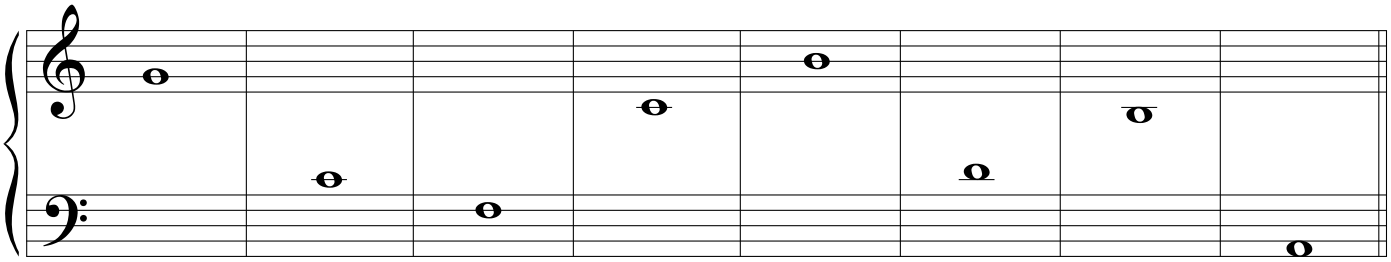

Write the letter name for each note.

___ ___ ___ ___ ___ ___ ___ ___

The Grand Staff

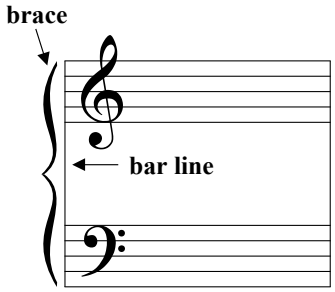

The **grand staff** represents the treble staff and bass staff joined together.

The brace is a curved line and bar line that combines the treble and bass staff.

A ledger line is a small line added to the note when it is either above or below the staff.

The Middle C note is on the ledger line that is between the treble and bass staff.

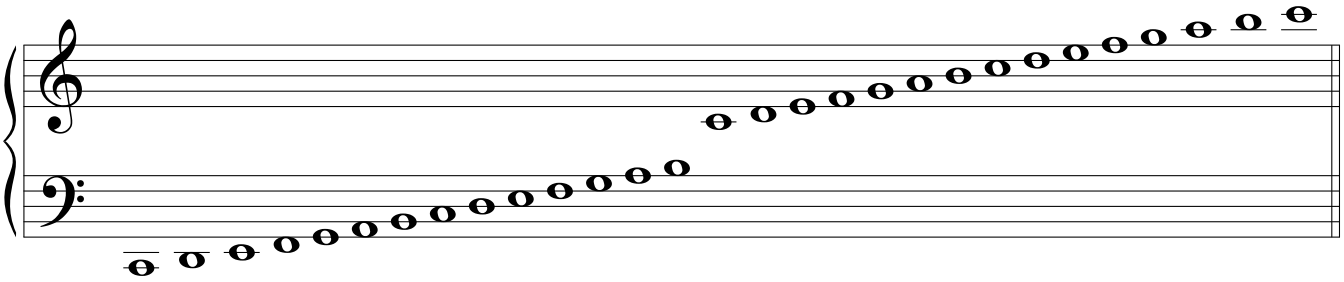

C D E F G A B C D E F G A B C D E F G A B C D E F G A B C

1.

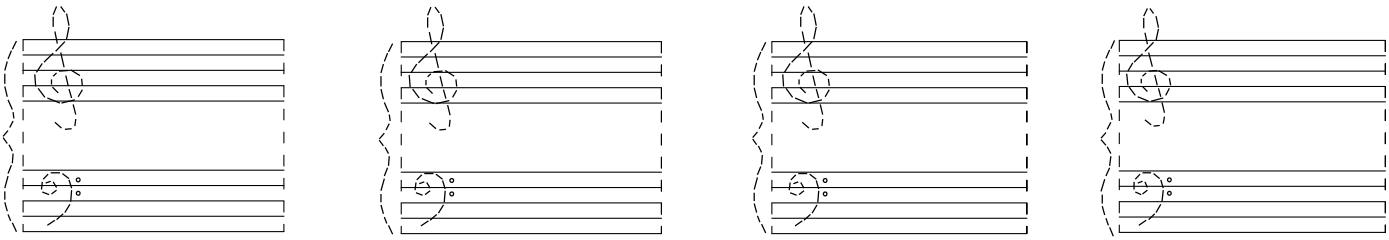

Draw the grand staff by tracing the braces, bar lines, and clefs.

2.

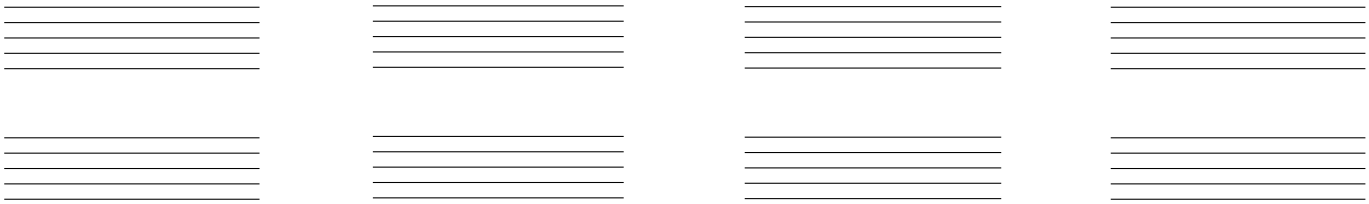

Turn the following staff into grand staff by adding braces, bar lines, and clefs.

3.

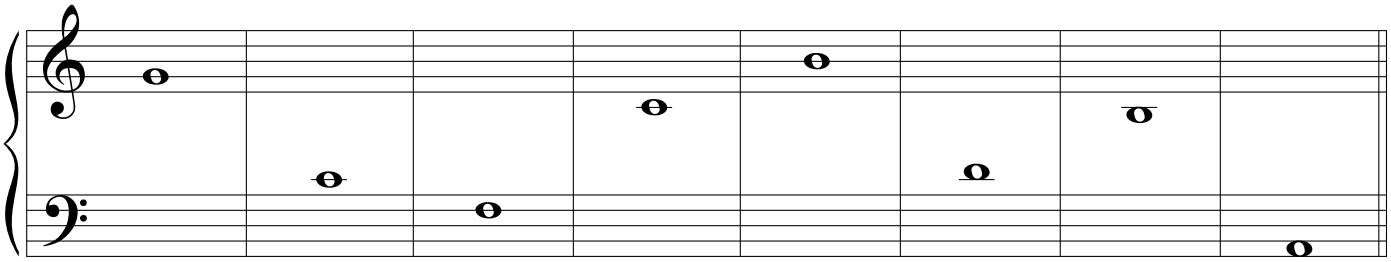

Write the letter name for each note.

___ ___ ___ ___ ___ ___ ___ ___